Multiplication Build Up

Repeated Addition
5+5+5+5+5+5 is the same as 5x6
2+2+2 is the same as 2x3

Write multiplication facts to show how many legs there are in each set of animals.

1

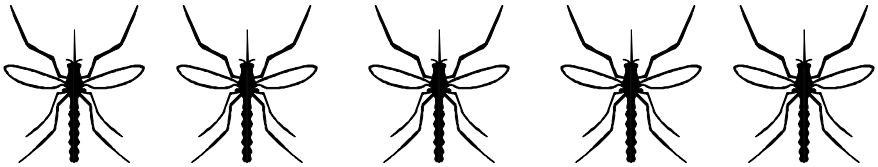

2

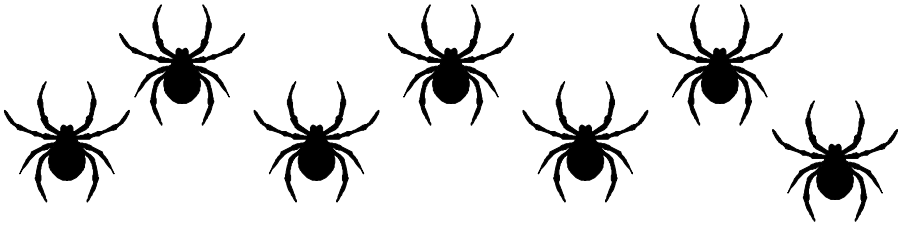

3

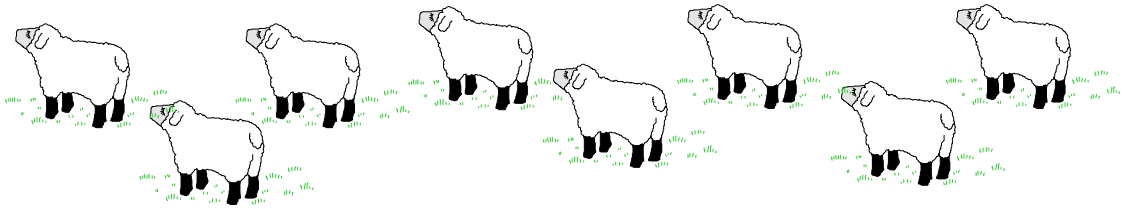

4

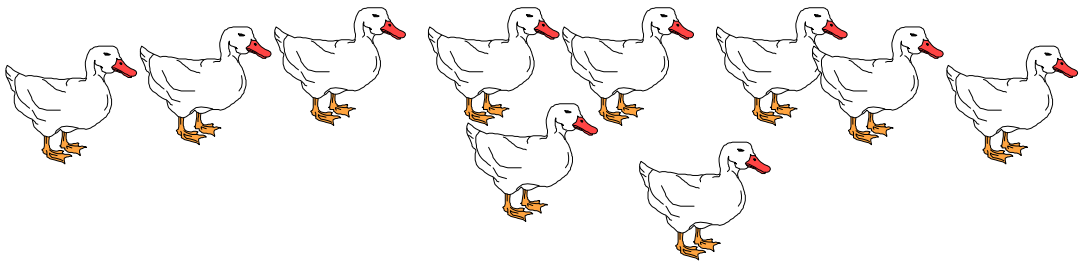

5

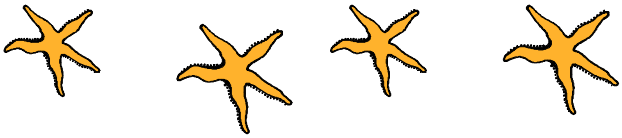

6

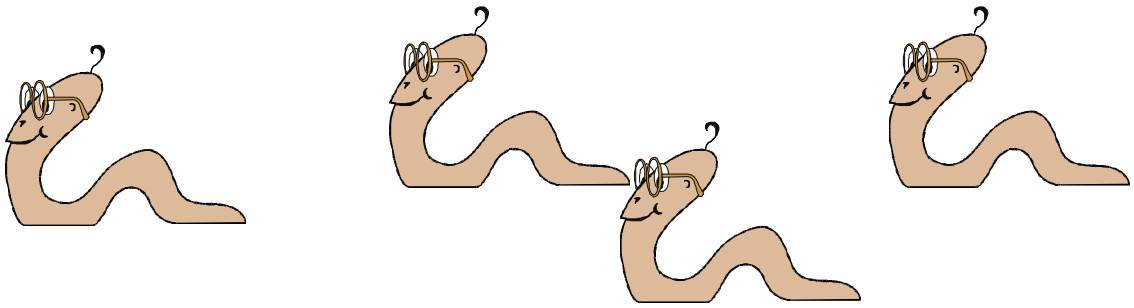