LI: Calculate the area of a Shape formed from rectangles

1

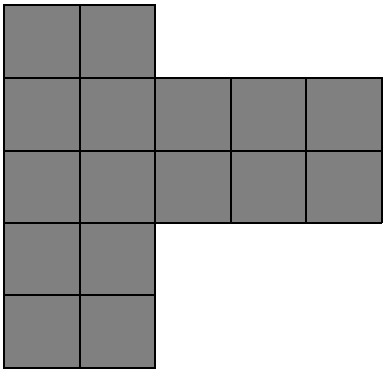

2

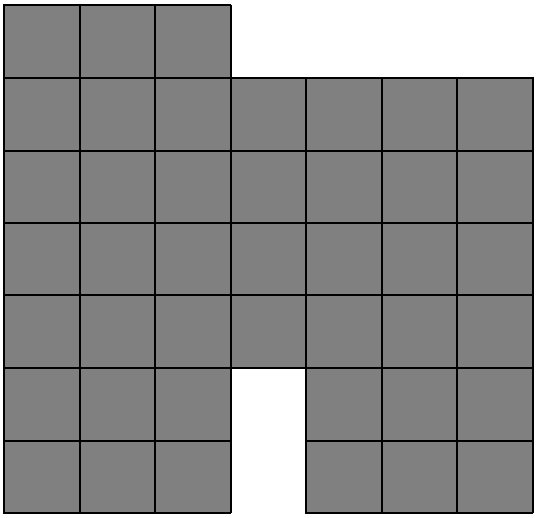

3

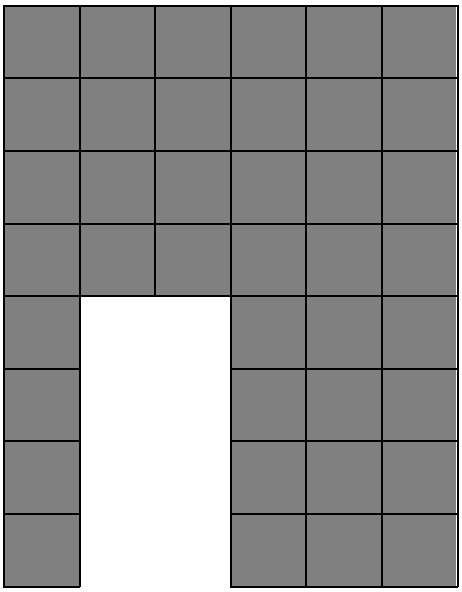

4

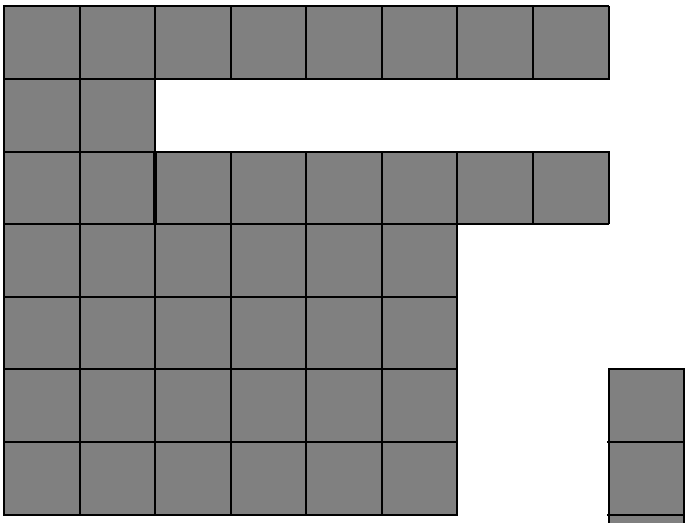

5

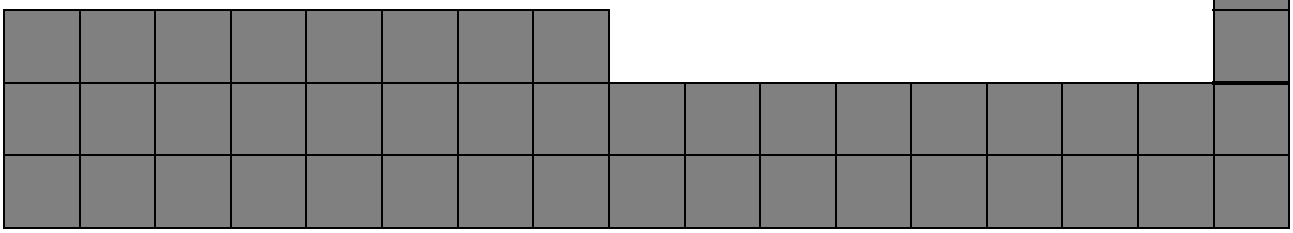

If you are finished:
Which shape has the biggest perimeter?

LI: Calculate the area of a Shape formed from rectangles (2 or 3 rectangles)

1

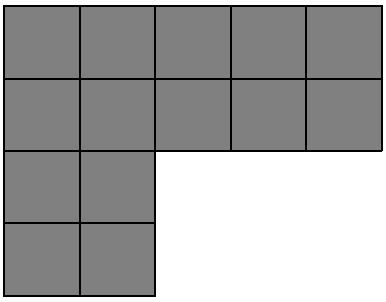

2

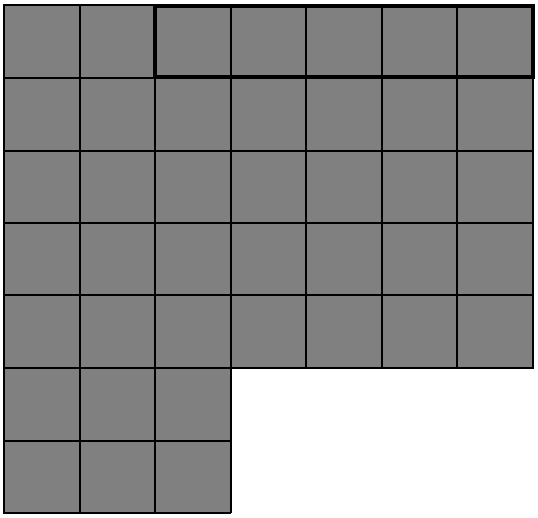

3

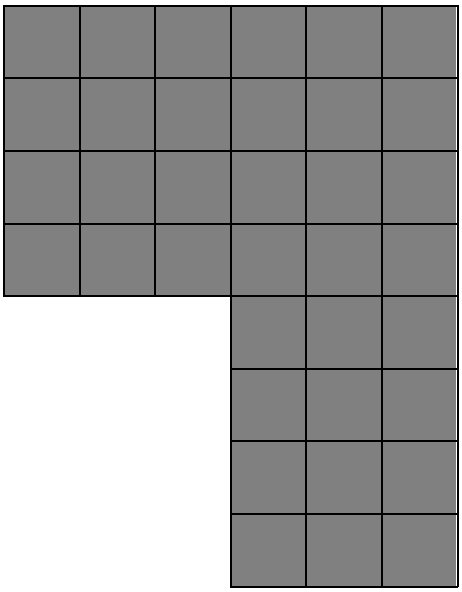

4

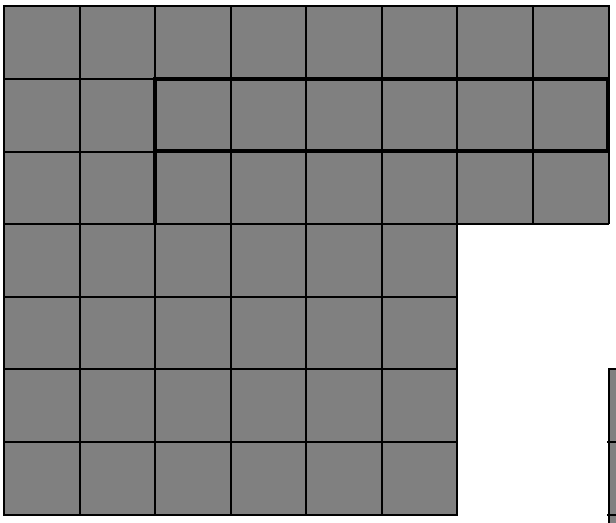

5

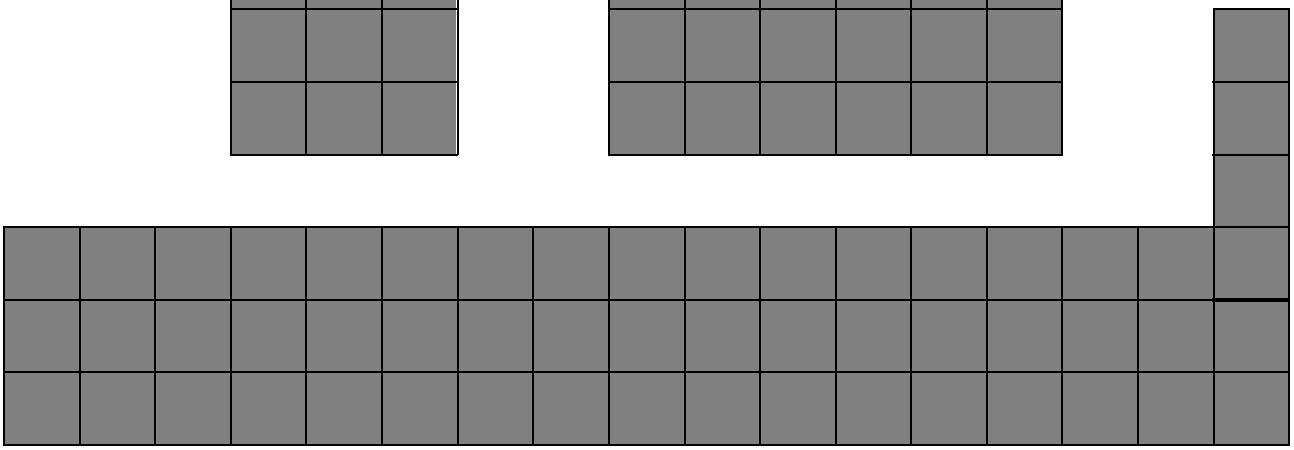

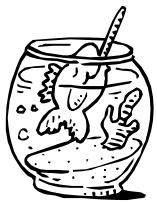

If you are finished:
Which shape has the biggest perimeter?

LI: Calculate the area of a Shape formed from rectangles using a calculator

1

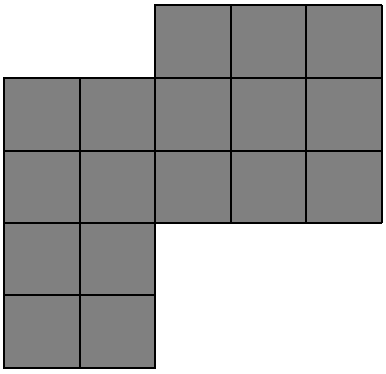

2

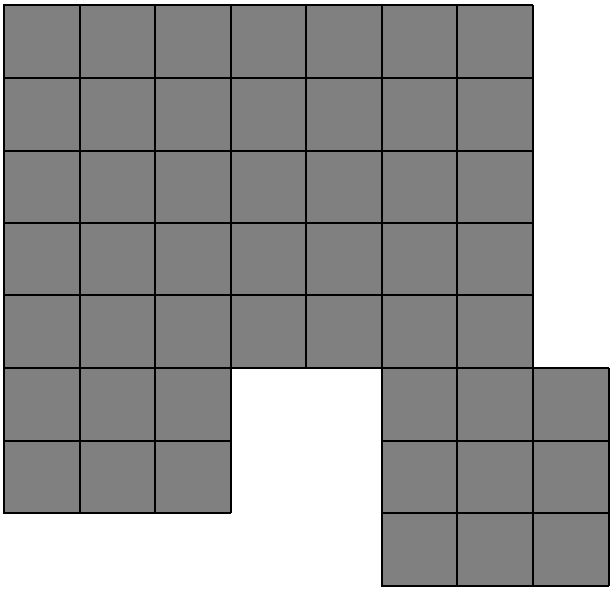

3

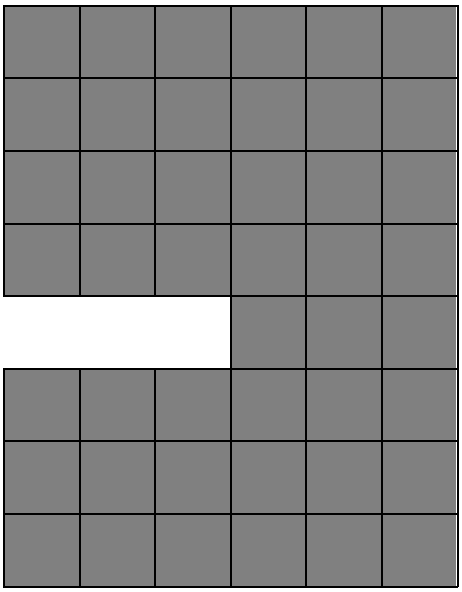

4

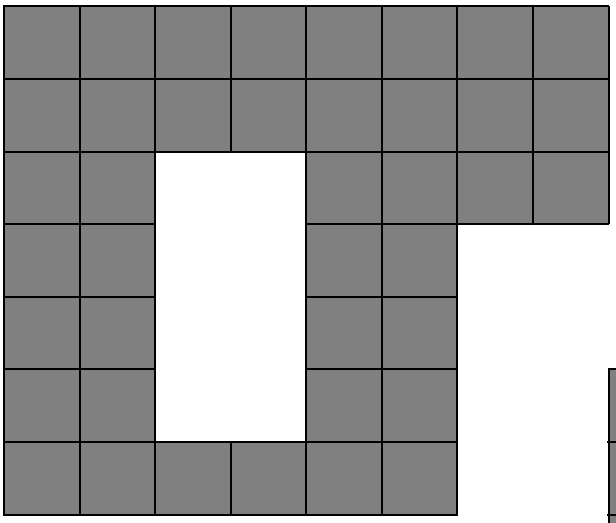

5

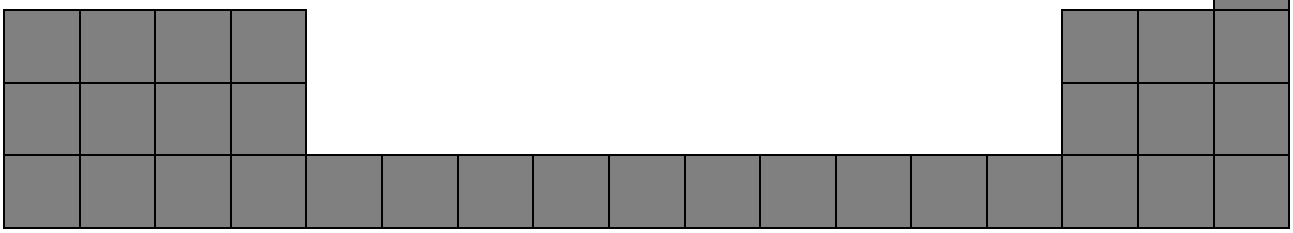

If you are finished:

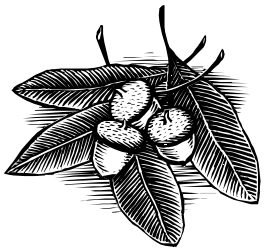

Which shape has the biggest perimeter?

LI: Calculate the area of a Shape formed from rectangles using a calculator

1

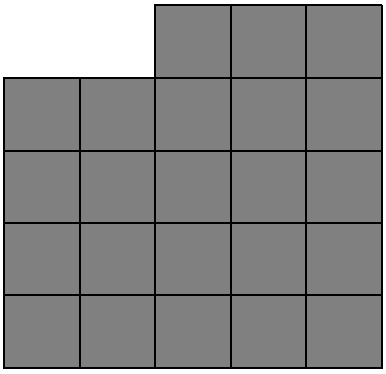

2

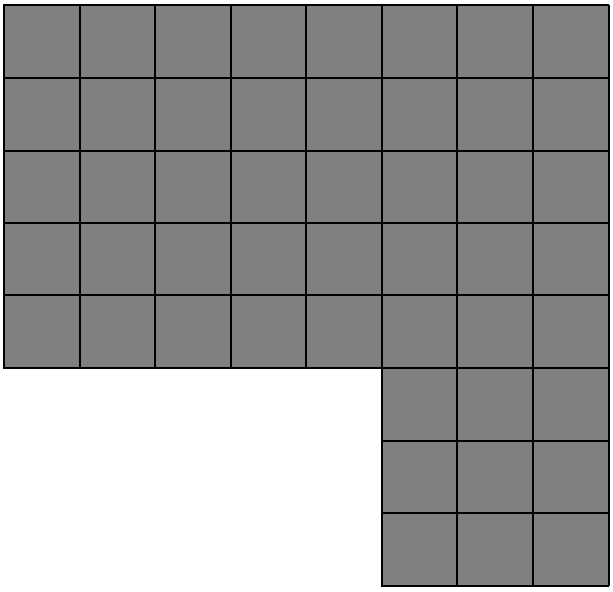

3

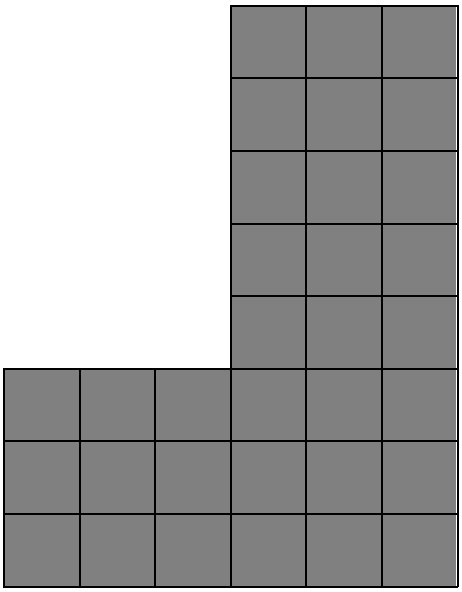

4

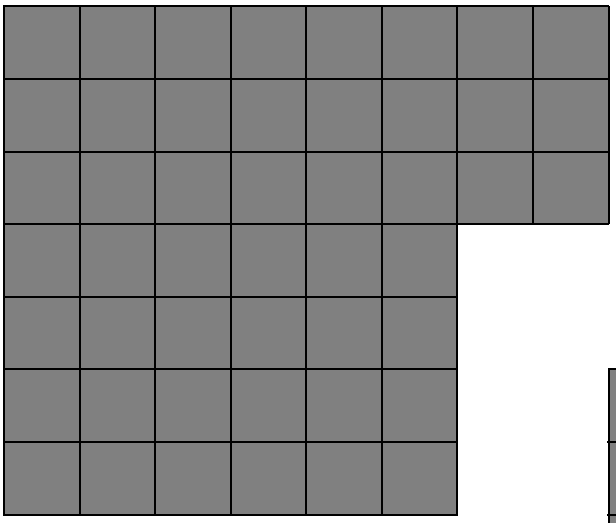

5

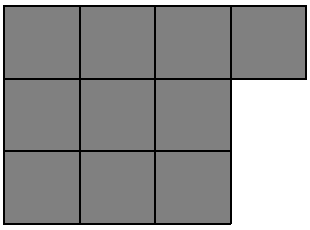

6

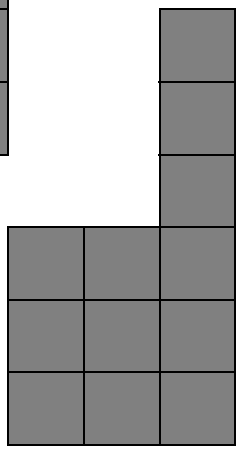

If you are finished:

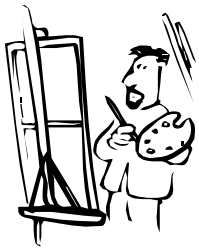

Which shape has the biggest perimeter?

LI: Calculate the area of 2D shapes formed from rectangles

1

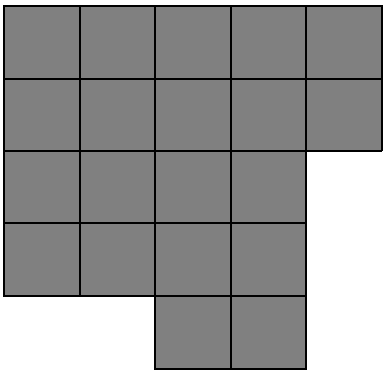

2

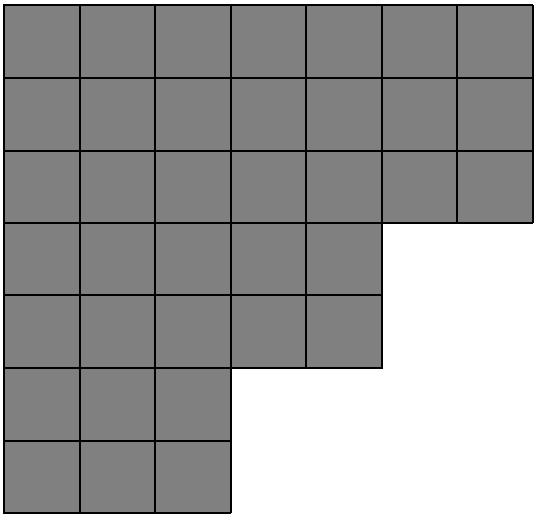

3

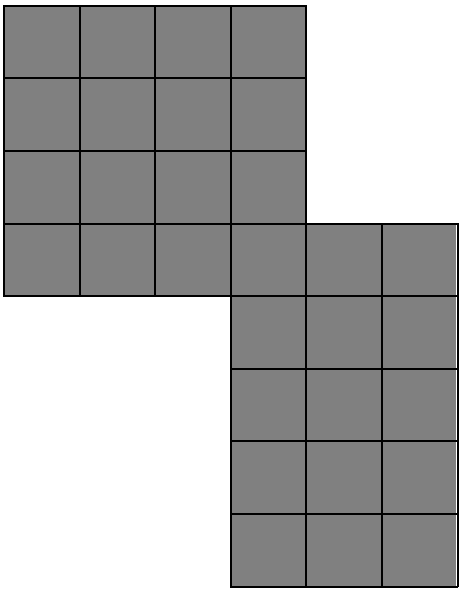

4

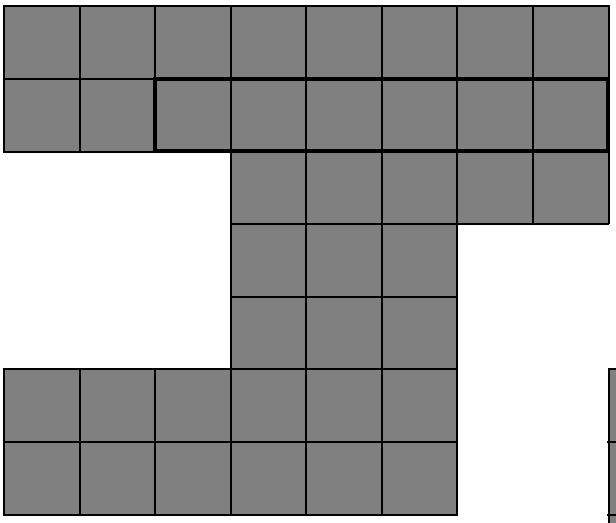

5

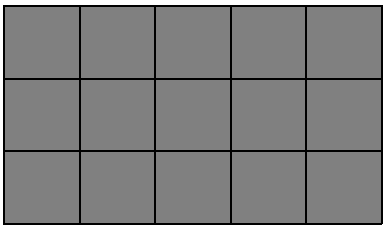

6

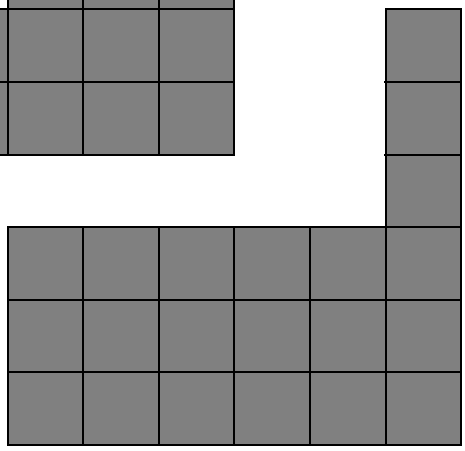

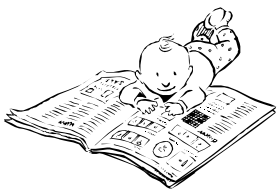

If you are finished:
Which shape has the biggest perimeter?
Which shape has the smallest perimeter?