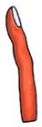

LO reinforce vocabulary for addition and subtraction

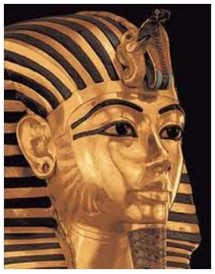

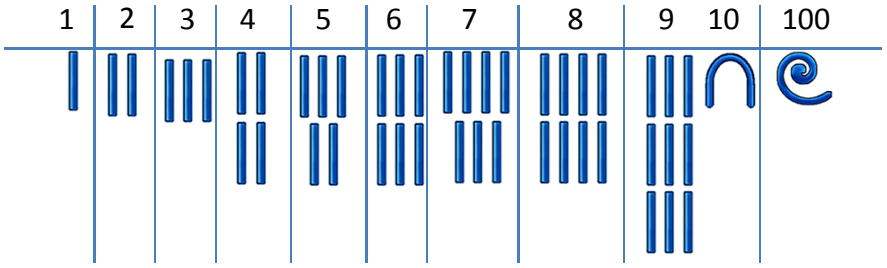

Pharaoh Tutankhamen says...

1	Increase 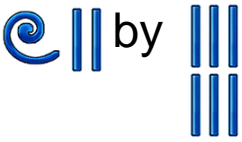 by
2	Find the sum of 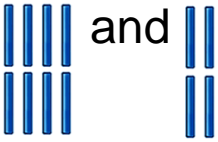 and
3	What is the difference between 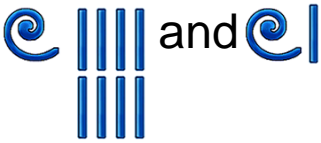 and ?
4	What is the total of 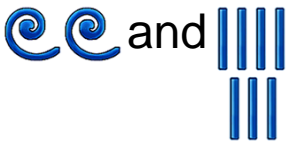 and ?

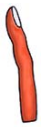

LO reinforce vocabulary for addition and subtraction

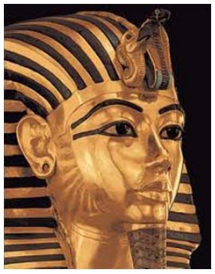

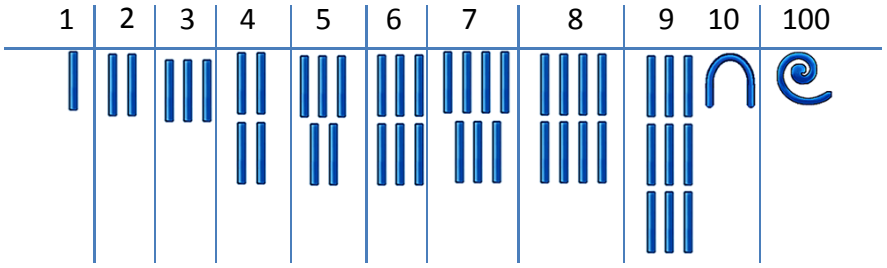

Pharaoh Tutankhamen says...

5	Reduce 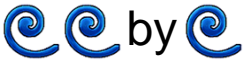 by
6	What is 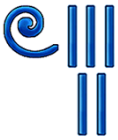 fewer than 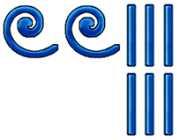 ?
7	How many more is 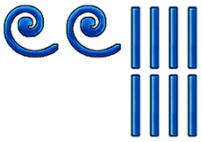 than 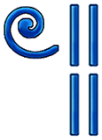 ?
8	What is the sum of 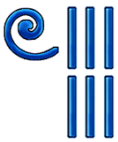 and 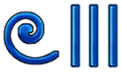 ?

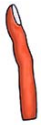

LO reinforce vocabulary for addition and subtraction

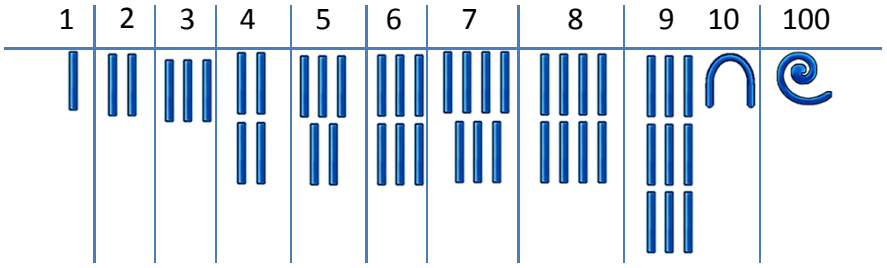

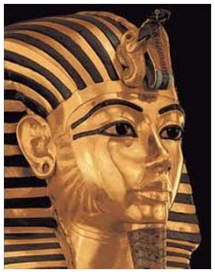

Can you make up your own problems for Pharaoh Tut?

a	
b	
c	
d	

LO Solve story problems about numbers in real life

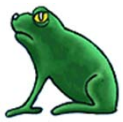

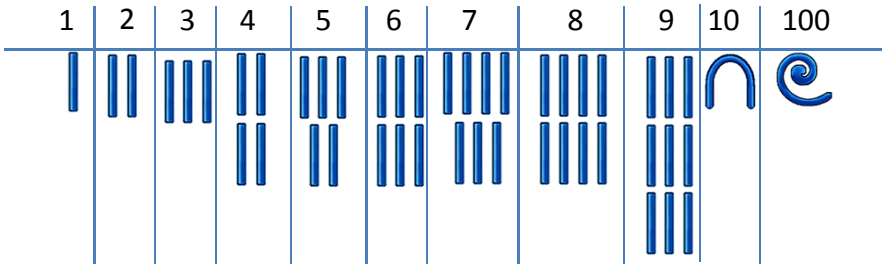

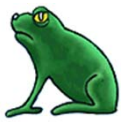

1	The pharaoh's wife has a new necklace. It is made from scarab beads and turquoise beads. How many beads are in the necklace altogether?
2	A workman cuts stone blocks each day. At lunchtime he has cut blocks. How many blocks does he still have to cut?
3	A workman moves granite blocks and limestone blocks each day. In one week, how many blocks does he move altogether?
4	The Sphinx is metres tall. The Great Pyramid is metres tall. How much taller is the Great Pyramid than the Sphinx?

LO Solve story problems about numbers in real life

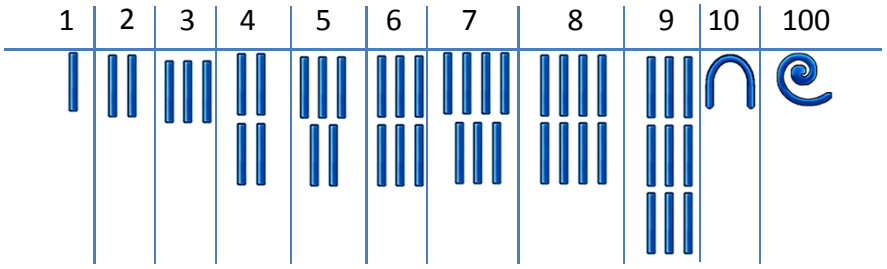

5	The pharaoh's boat has 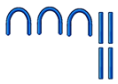 oars along each side, and 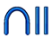 oars at its stern. How many oars does it have altogether?
6	Now make up your own Egyptian word problems.

LO Solve story problems about numbers in real life

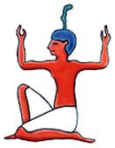

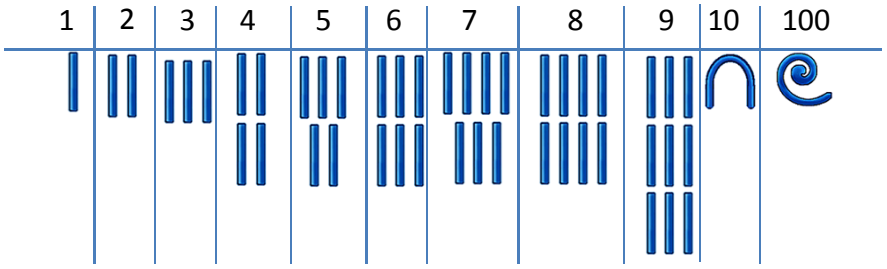

1	Pharaoh Rameses' wife has a new necklace. It is made from turquoise beads and scarab beads. How many beads are in the necklace altogether?
2	The Great Pyramid is metres tall. The Sphinx is metres tall. How much taller is the Great Pyramid than the Sphinx?
3	A boat is taking granite from Aswan to Cairo. It has already travelled kilometres. There are kilometres further to go. How far is the journey from Aswan to Cairo?
4	There are steps between the entrance to the pyramid and the pharaoh's tomb. The explorers have gone down steps. How many more steps do they have to go?

LO Solve story problems about numbers in real life

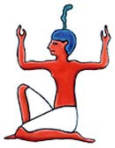

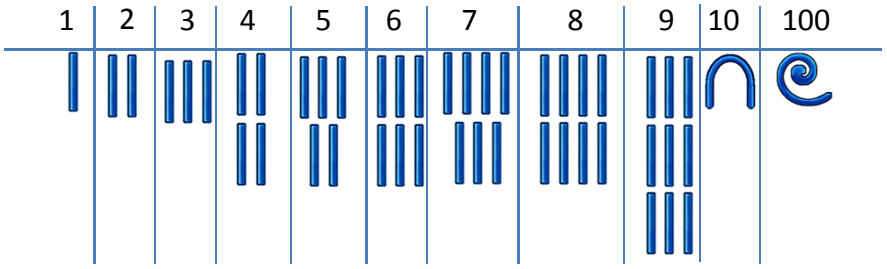

5	To build the Great Pyramid at Giza, the builders needed 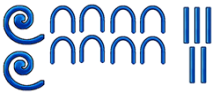 blocks of stone each day. At midday one day the builders had used 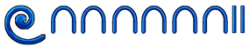 blocks of stone. How many more did they need to use?
6	Pharaoh Tutankhamen bought a scarab amulet costing 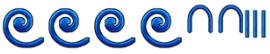 deben and a ankh amulet for 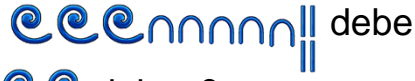 deben how much change did he get from 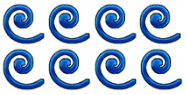 deben?
7	Now make up your own Egyptian word problems