FINDING DIFFERENCES BETWEEN POSITIVE NUMBERS

Use the number lines to find the difference between these sets of numbers.

A. 74 and 125

70 80 90 100 110 120 130

Write your own numbers onto these lines

B. 63 and 147

60 150

C. 95 and 215

90 220

D. 81 and 190

80 190

E. 37 and 265

30 270

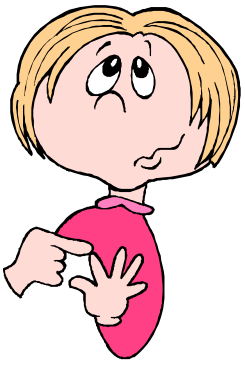

F. 101 and 215

101 215

FINDING DIFFERENCES BETWEEN POSITIVE NUMBERS

Use the number lines to find the difference between these sets of numbers.

A. - 9 and 12

-8 -6 -3 0 3 6 9

Write your own numbers onto these lines

B. 6 and 9

-6 9

C. -12 and 12

-12 12

D. -7 and 6

-7 6

E. 15 and 26

-15 26

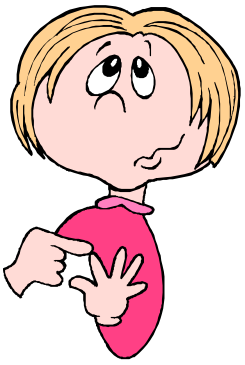

F. -10 and 21

-10 21

FINDING DIFFERENCES BETWEEN POSITIVE NUMBERS

Use the number lines to find the difference between these sets of numbers.

A. -45 and -9

-45 -40 -35 -30 -25 -20 -15 -10 -9

Write your own numbers onto these lines

B. 28 and -2

-28 -2

C. -31 and -12

-31 -12

D. -33 and -15

-33 -15

E. -20 and -3

-20 -3

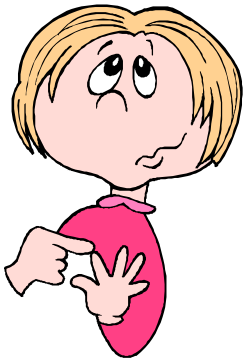

F. -45 and -8