Unit 27 - HomeWork - May the maths be with you!

Star Wars Maths - Position

5		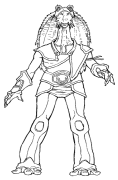			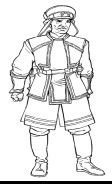
4	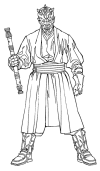			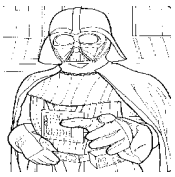	
3			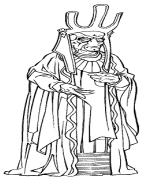		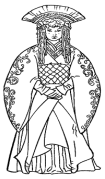
2		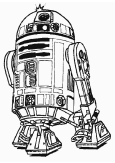	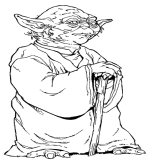		
1	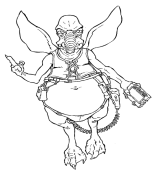			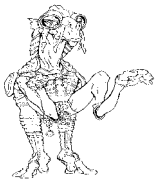	
	A	**B**	**C**	**D**	**E**

Where are these Star Wars characters on the grid?

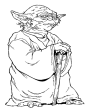	
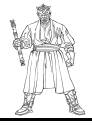	
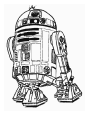	
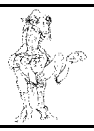	
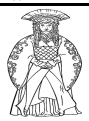	

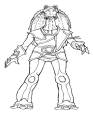	
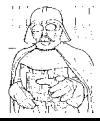	
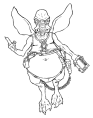	
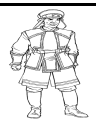	
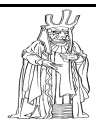	